Geometrie - Aufgaben : *Grundlagen 4*

1)

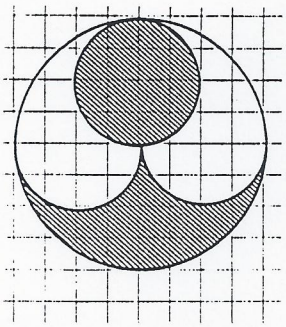

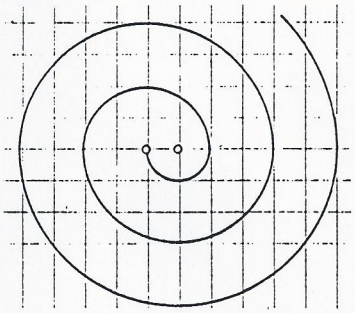

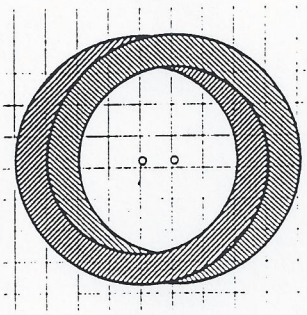

Zeichne die folgenden Figuren nach :

2)

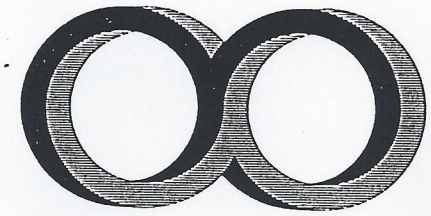

Versuche auch diese Figur selber zuzeichnen :

(freiwillig)

3)

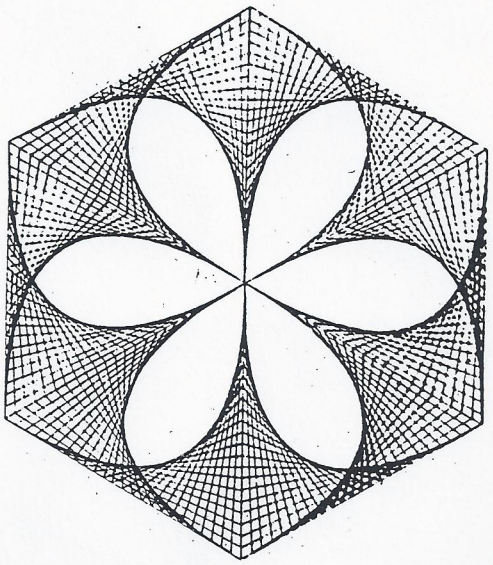

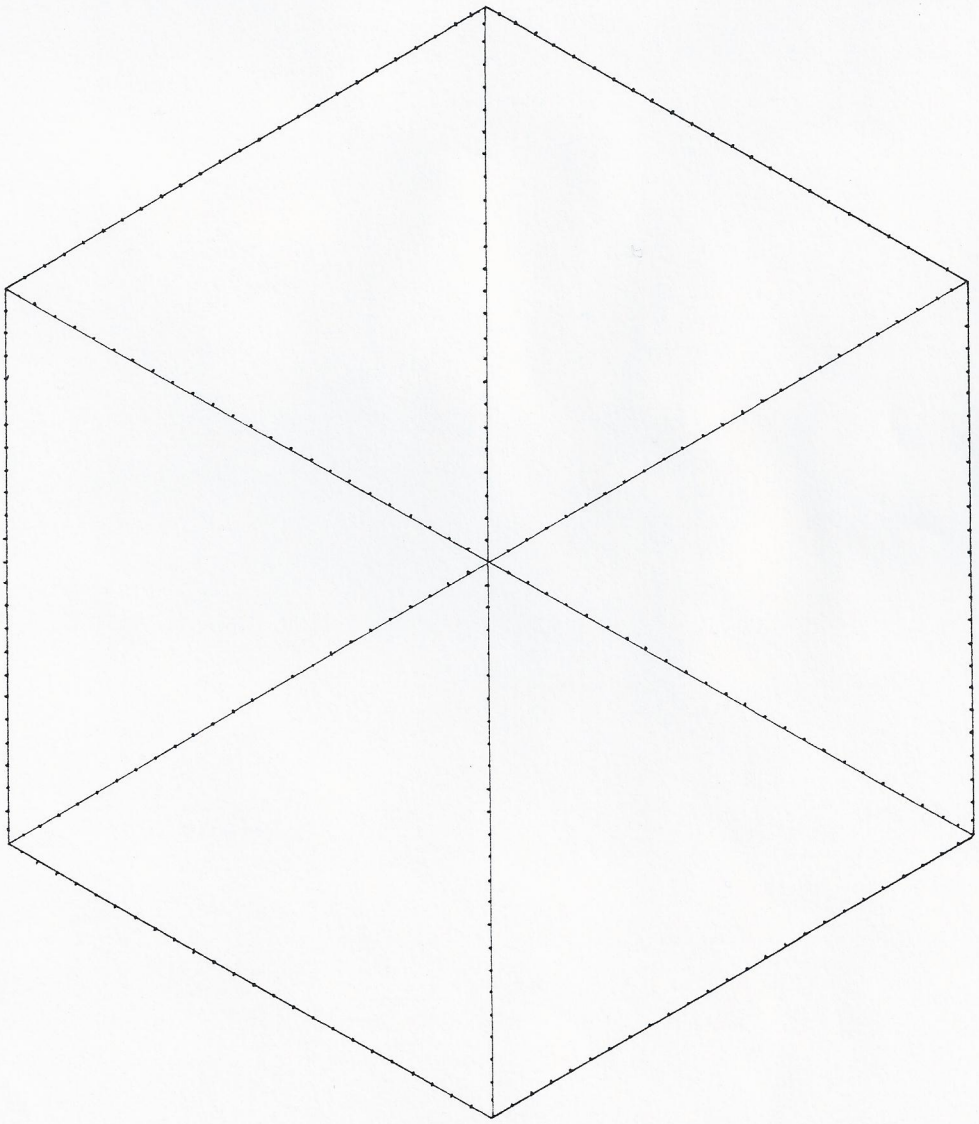

die 'wirklich' letzte Strichübung :